Reading a Pie Graph

Name:

Use the graph to solve.

Class Election Results

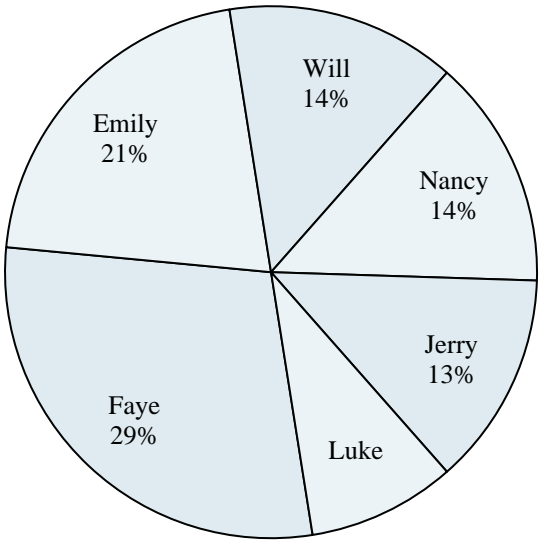

1) Who won the election?

2) Who got the least number of votes?

3) What percent of people voted for Luke?

4) What percent of people voted for either Nancy or Emily?

5) Which two candidates had about half the votes?

Favorite Superhero

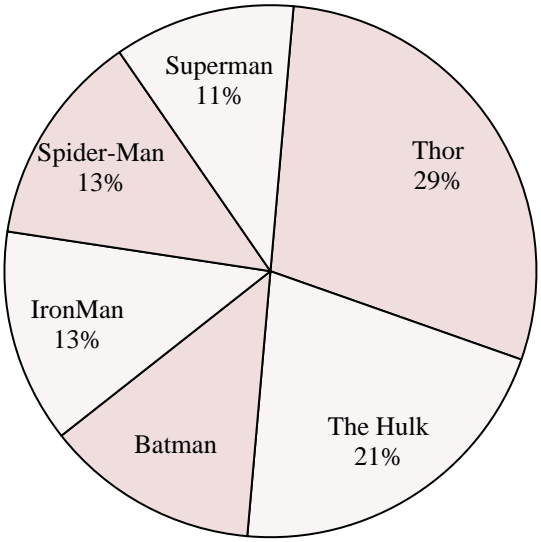

6) Which hero was the most popular?

7) Which hero was the least popular?

8) What percent of people said Batman was their favorite?

9) What percent of people said either Spider-Man or Superman was their favorite?

10) Which two heroes did about half the people say was their favorite?

Answers

1. _____
2. _____
3. _____
4. _____
5. _____
6. _____
7. _____
8. _____
9. _____
10. _____

1-10	90	80	70	60	50	40	30	20	10	0

Name: **Answer Key**

Use the graph to solve.

Class Election Results

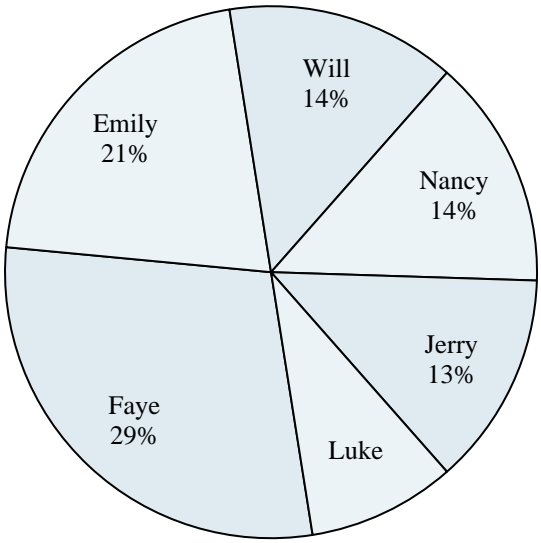

1) Who won the election?

2) Who got the least number of votes?

3) What percent of people voted for Luke?

4) What percent of people voted for either Nancy or Emily?

5) Which two candidates had about half the votes?

6)

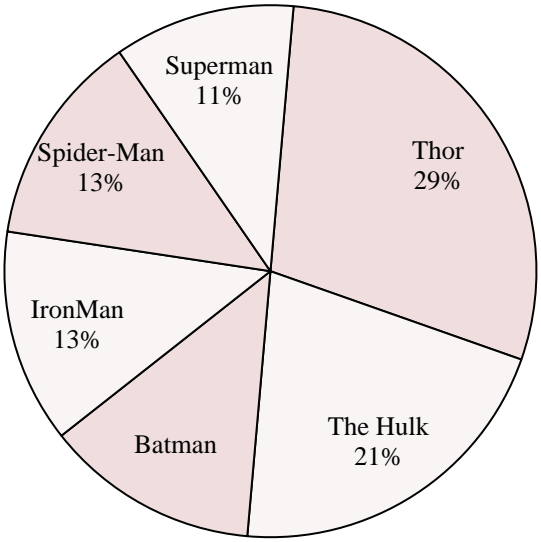

Which hero was the most popular?

7) Which hero was the least popular?

8) What percent of people said Batman was their favorite?

9) What percent of people said either Spider-Man or Superman was their favorite?

10) Which two heroes did about half the people say was their favorite?

Favorite Superhero

Answers

1. Faye
2. Luke
3. 9%
4. 35%
5. Faye & Emily
6. Thor
7. Superman
8. 13%
9. 24%
10. Thor & The Hulk

1-10	90	80	70	60	50	40	30	20	10	0